As horas

- Pinta de **azul** a resposta certa.

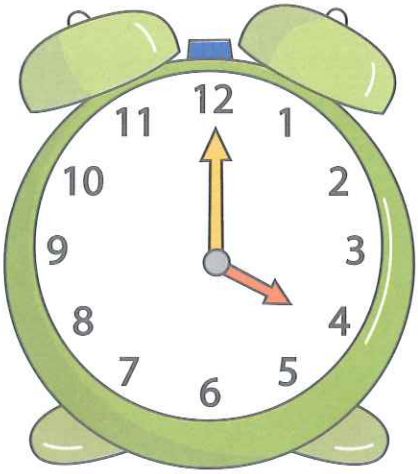

Que horas indicam os relógios?

- Observa o exemplo:

2:00 | 4:00 | 3:00 | 5:00

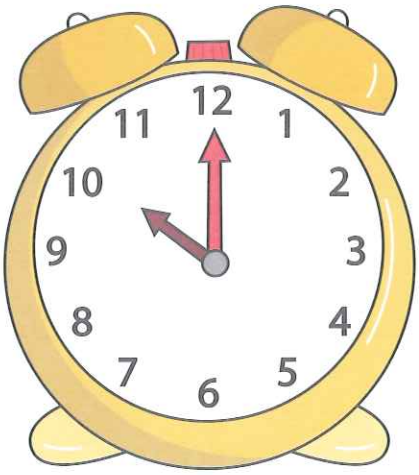

9:00 | 11:00 | 8:00 | 10:00

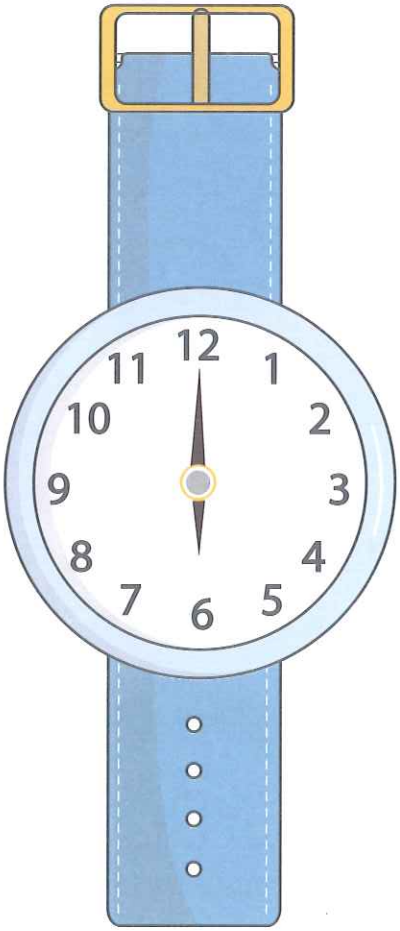

5:00 | 6:00 | 7:00 | 8:00