Problemas

- **Observar o número de frutos de cada qualidade. Calcular e completar de acordo com o número dos frutos indicados.**

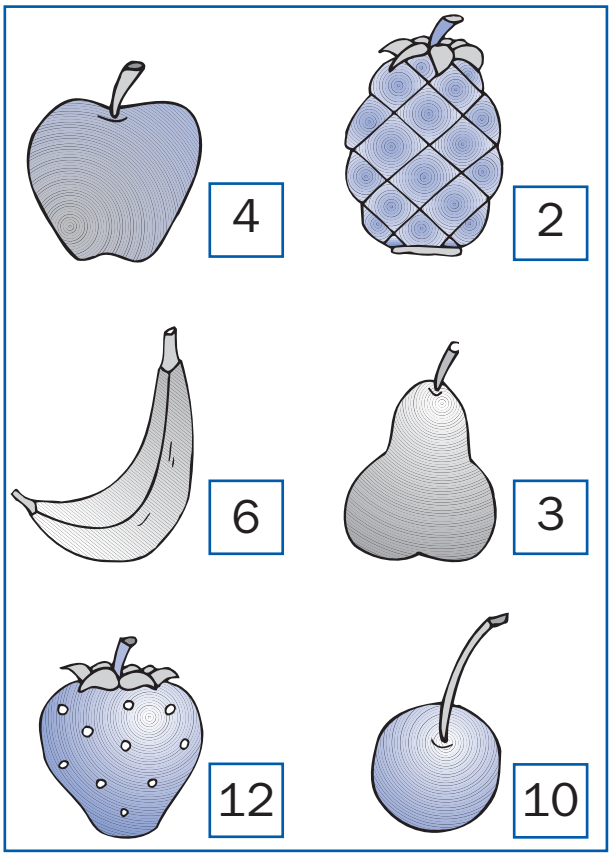

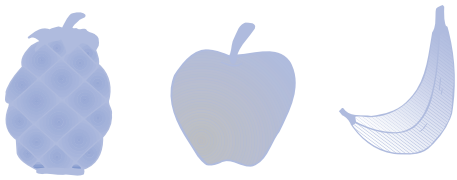

___ + ___ + ___ = ___

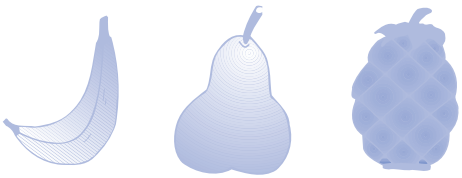

___ + ___ + ___ = ___

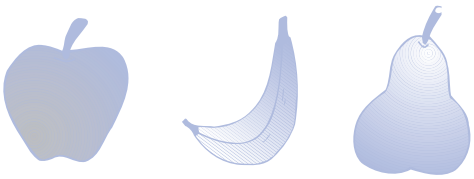

___ + ___ + ___ = ___

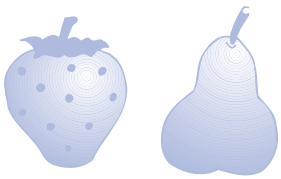

___ + ___ = ___

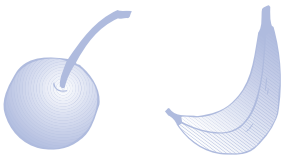

___ + ___ = ___

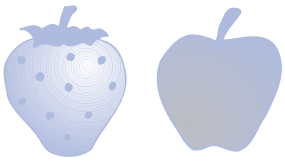

___ + ___ = ___

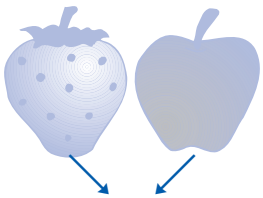

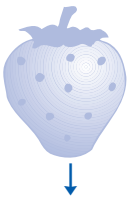

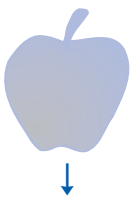

_____ – _____ = _____

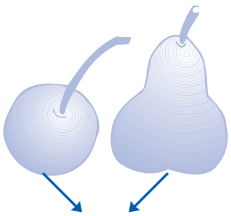

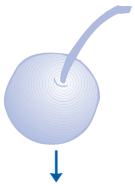

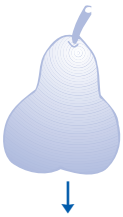

_____ – _____ = _____