Ficha 7

Nome: _____ **Data:** _____

1. Cobre e completa.

0	0	0	0	0	0	0	0	0	0	0	0	0	0	0	0	0
0	0															

2.

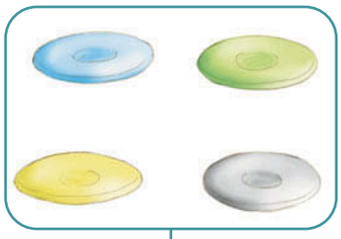

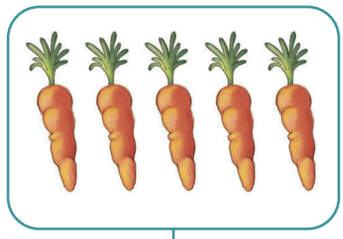

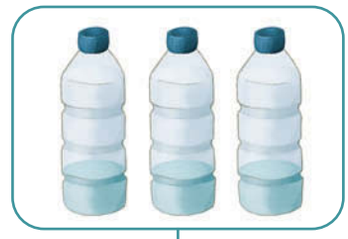

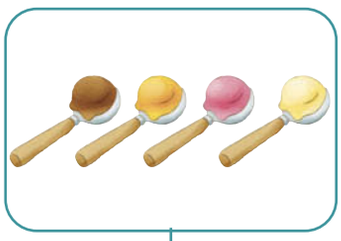

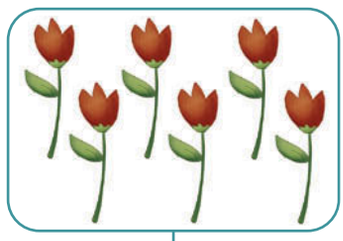

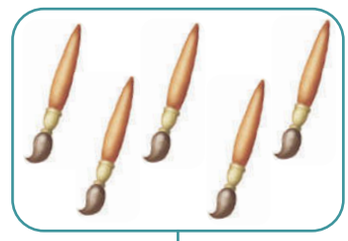

Assinala com **X** o conjunto que tem mais elementos.

3.

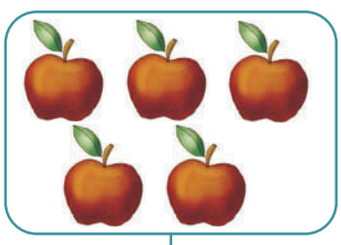

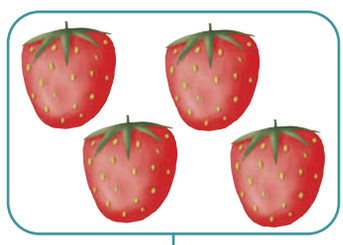

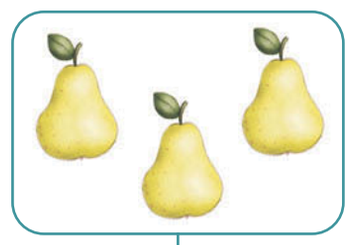

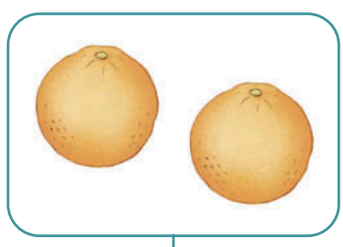

Assinala com **X** os conjuntos que têm zero elementos.

4.

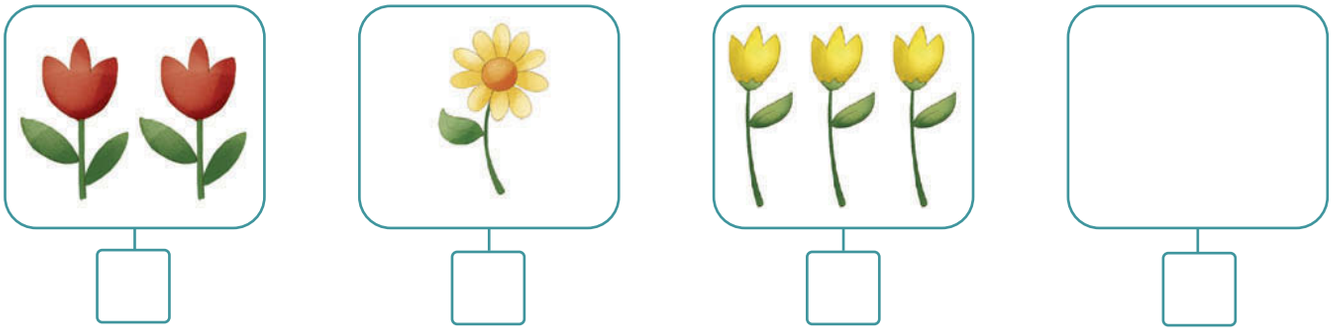

Escreve quantas flores tem cada conjunto.

5. Preenche a tabela, assinalando com **X** o número de elementos de cada conjunto.

	0	1	2	3
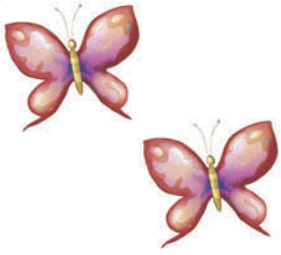				
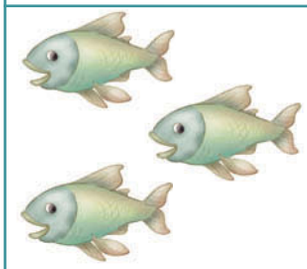				
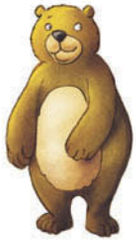				

6. Completa.

0	1	2	3

0	1	2	3

