A metade, a terça parte...

- Pinta metade de cada uma das figuras seguintes.

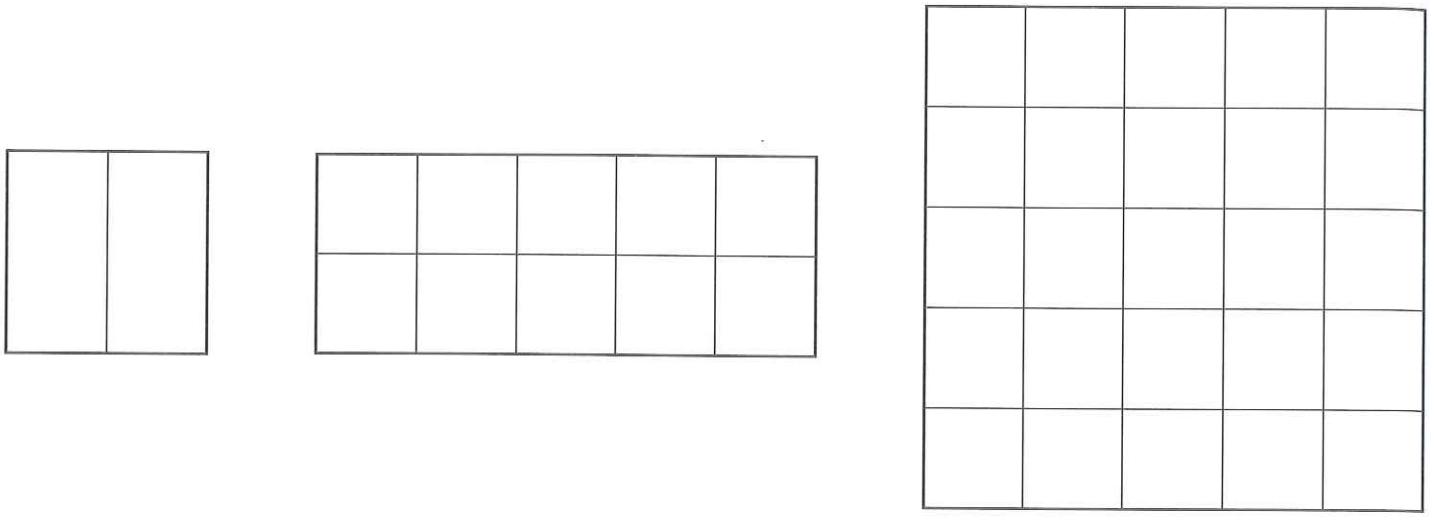

- Pinta um terço em cada uma das figuras seguintes.

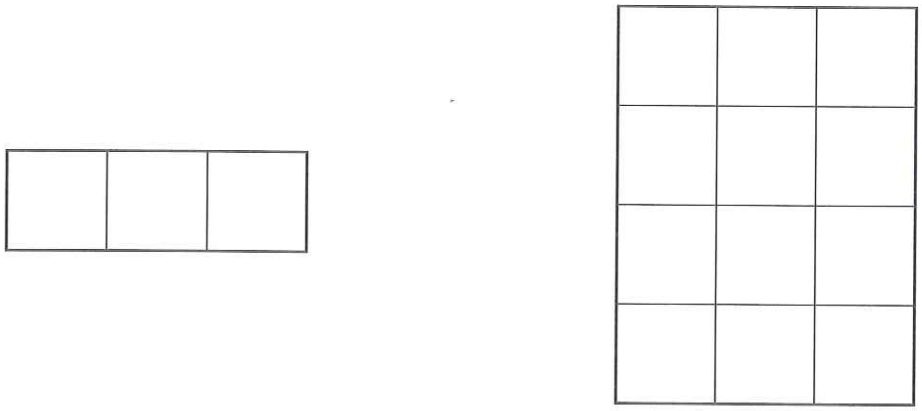

- Regista o número que representa metade de cada quantidade.

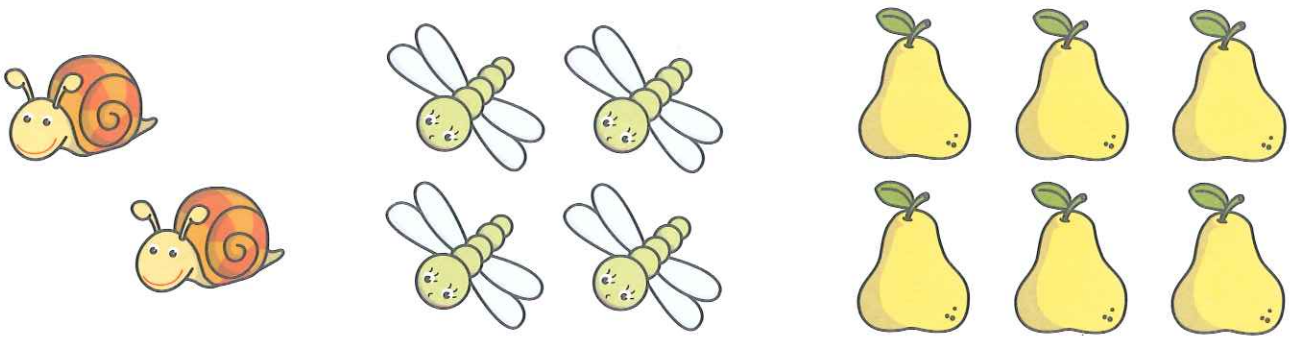

_____ _____ _____

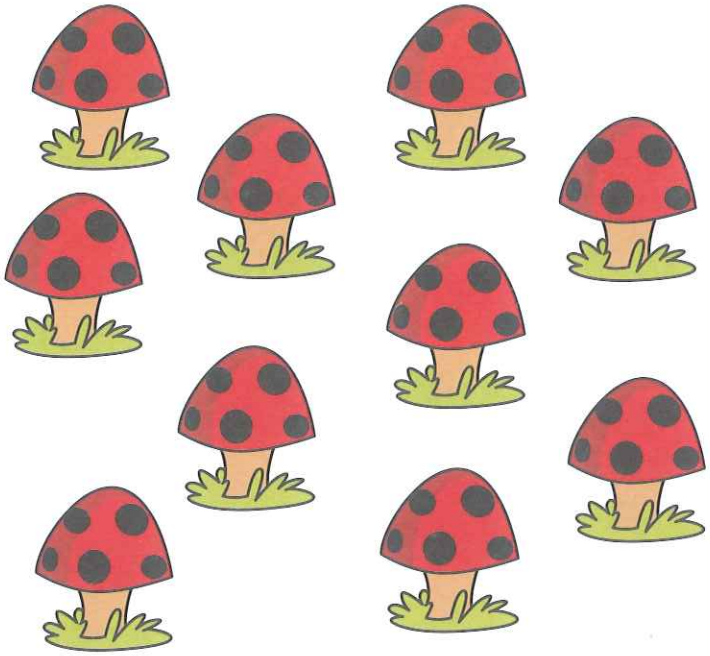

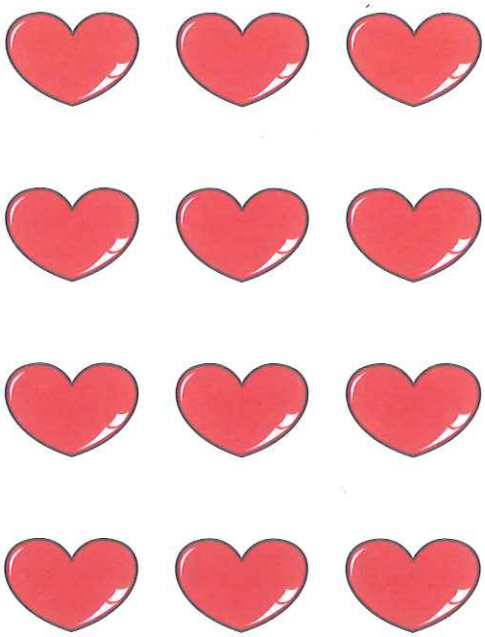

_____ _____

- Regista o número que representa um terço de cada quantidade.

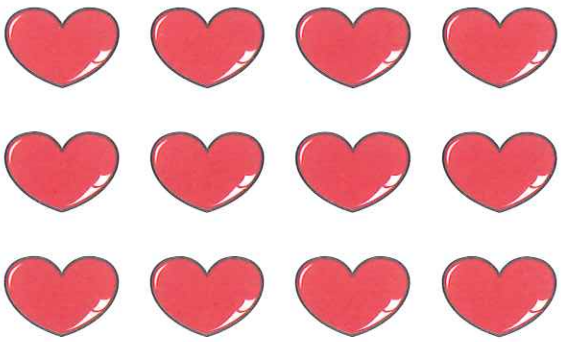

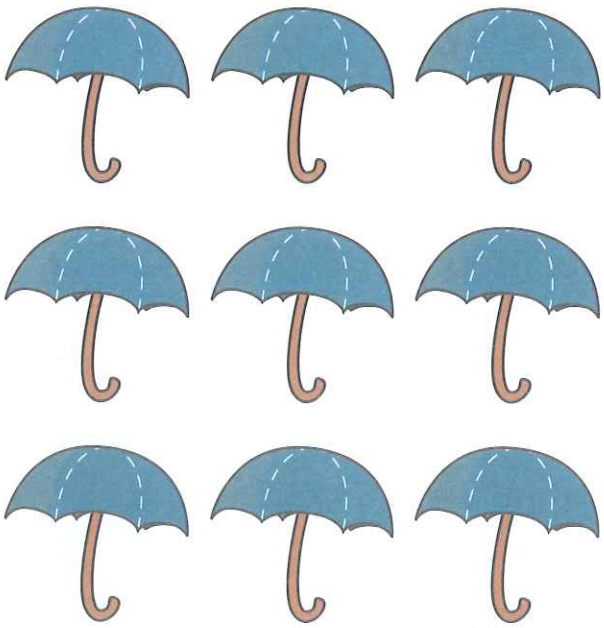

_____

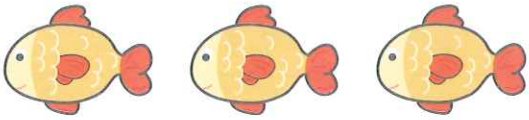

_____ _____