Números de 5 a 10

- Conta o número de moscas que o lagarto apanhou e escreve-o no respectivo quadrado.

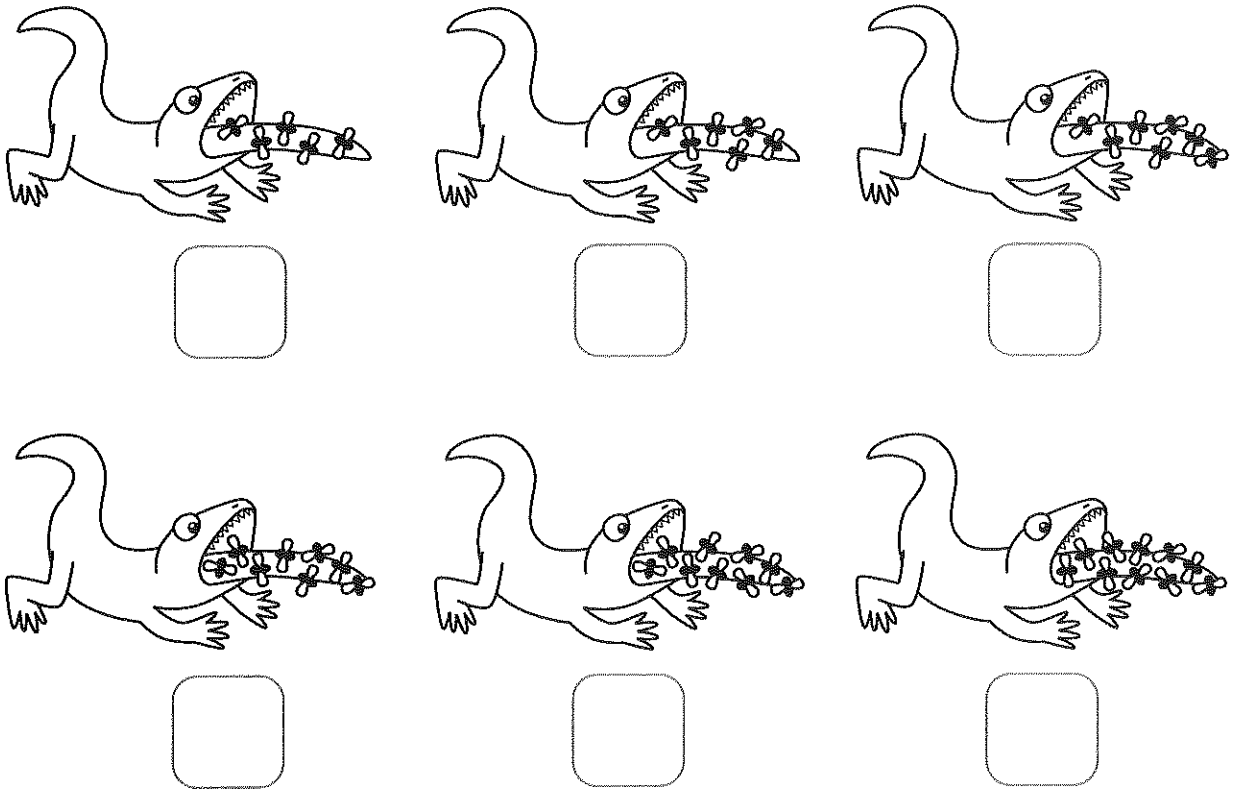

- Escreve nas carruagens do comboio os números que faltam.

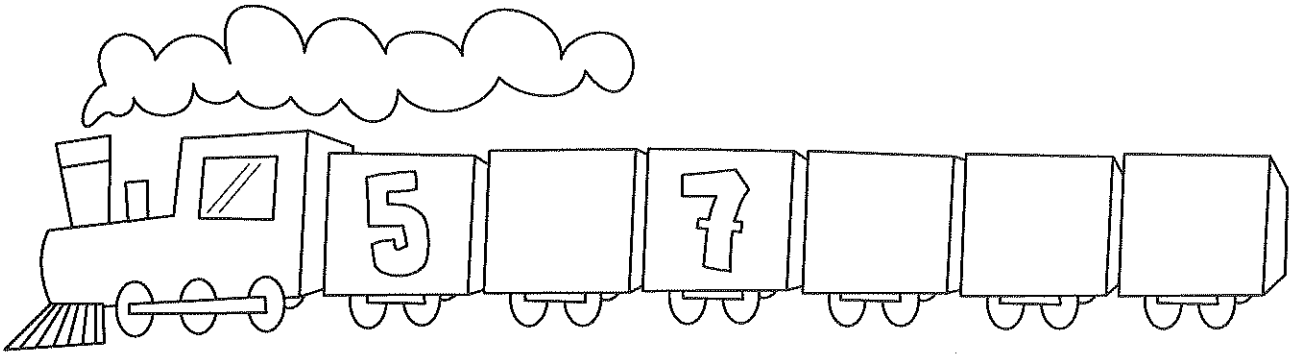

- Segue as setas e cobre os algarismos.

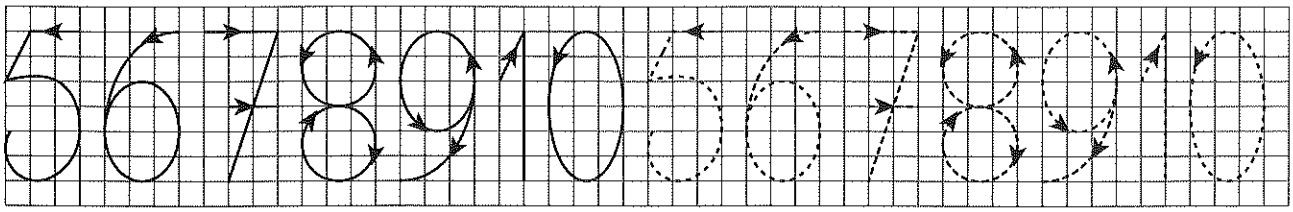