CMMAG © Porto Editora

Unidade, dezena e centena

Observa. Relembra.

■ = 1 unidade 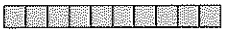 = 1 dezena 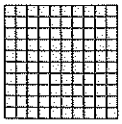 = 1 centena

1 *centena são* ..... *unidades*

- Completa o quadro.

	C	D	U	número	em português
					cento e quinze
	2	2	1		
				274	
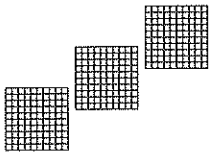					
				104	
					cento e dez
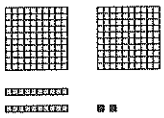	2	2	2		
	2	0	5		