Ficha 22

Nome: _____ **Data:** _____

1. Cobre e completa.

10	10	10	10	10	10	10	10	10	10	10	10	10	10	10	10
10	10														

2.

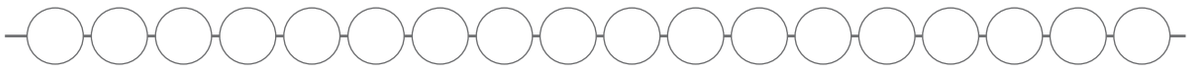

Pinta **10** contas no colar de contas.

3. Observa e completa com as pintas que faltam e com números de **1** a **9** sem repetires nenhum número.

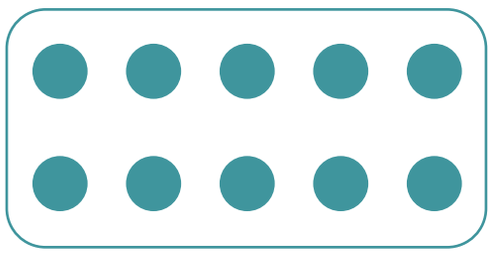

10

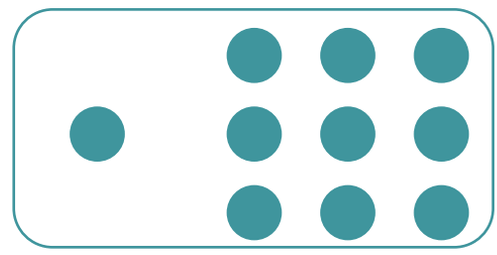

1 + 9 = 10

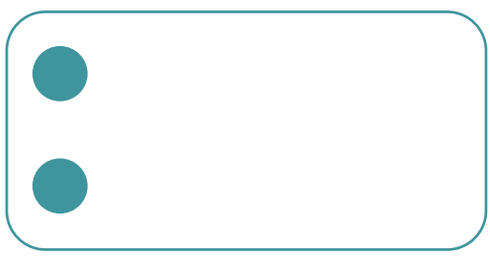

2 + ☐ = 10

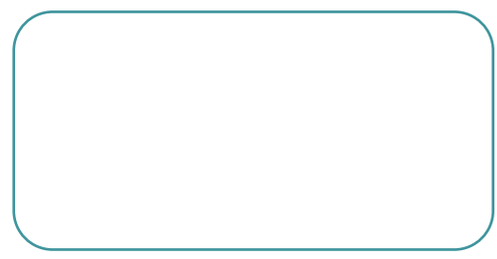

☐ + ☐ = 10

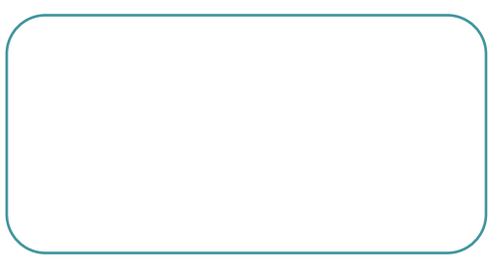

☐ + ☐ = 10

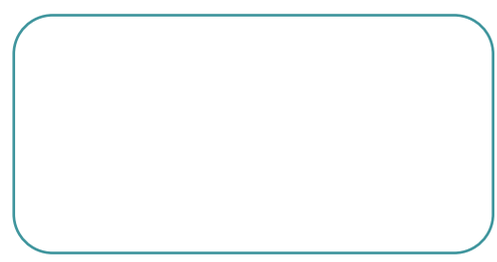

☐ + ☐ = 10

4.

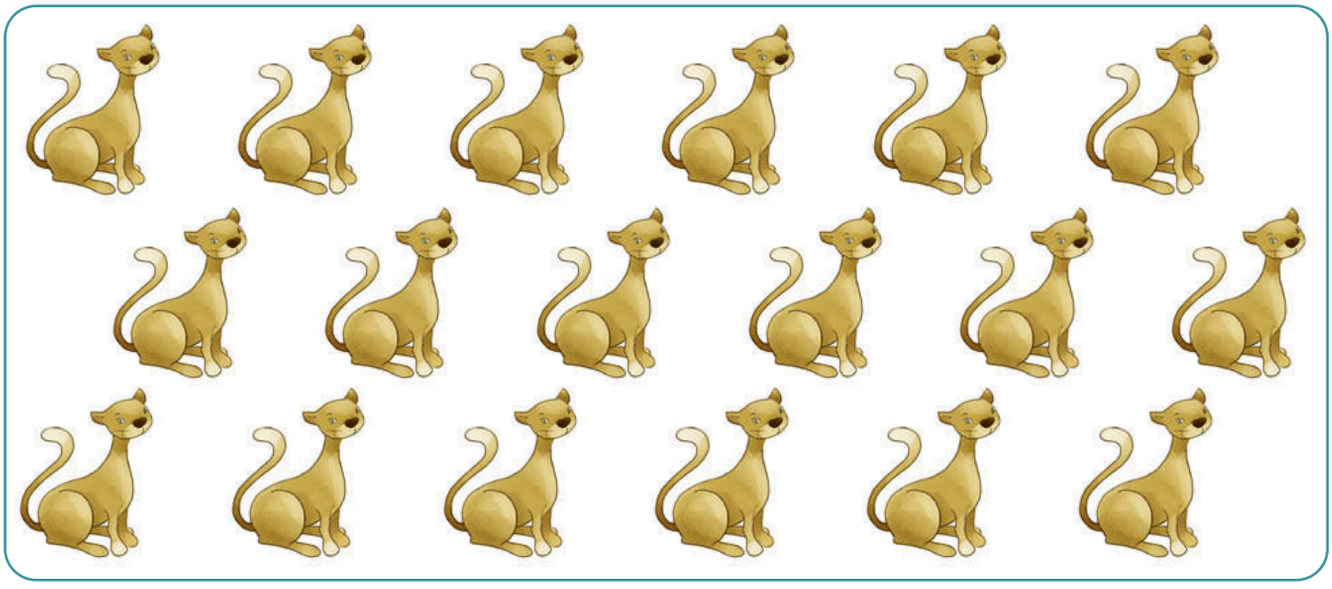

Rodeia **10** gatos.

5.

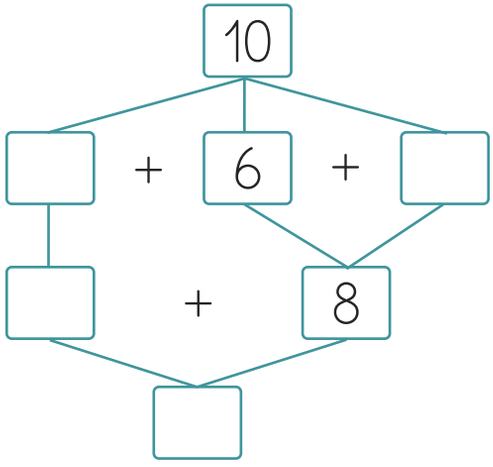

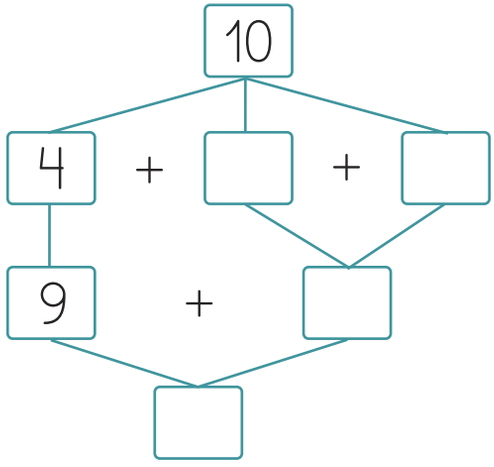

Completa.

6.

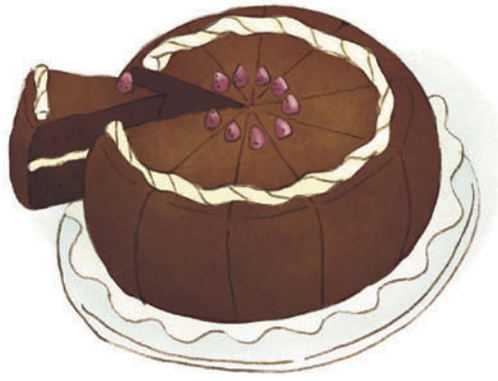

Numa pastelaria havia 10 fatias de bolo para vender.
No fim do almoço já se tinham vendido 7 fatias.
Quantas fatias sobraram?

Resposta: Sobraram ☐ fatias.