Vê para além de...
Tu és um detective!

- Descobre as quantidades totais que cada figura representa. Não te esqueças das pistas.

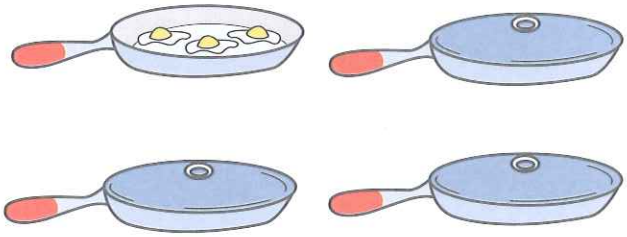

4 x 3 = _____

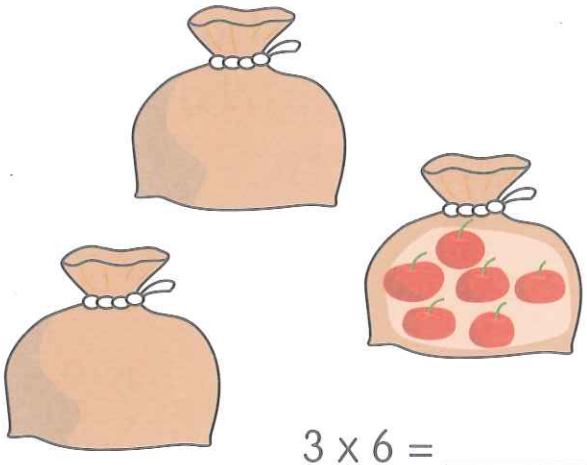

3 x 6 = _____

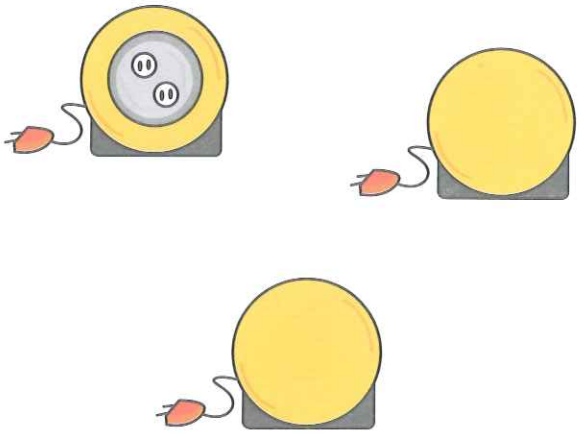

3 x 2 = _____

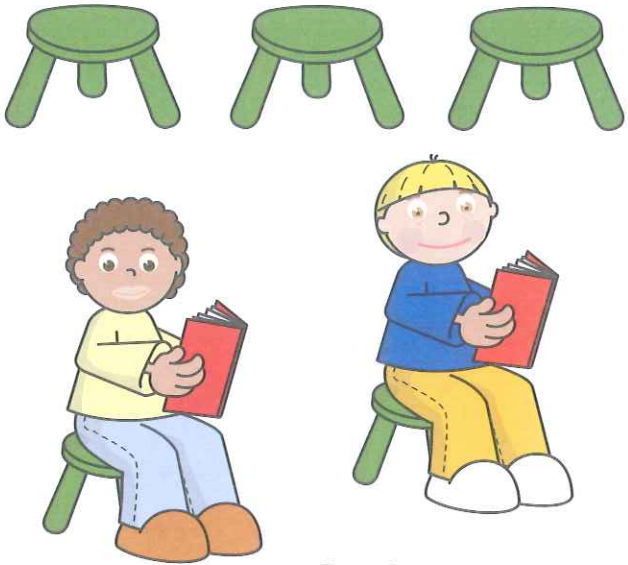

5 x 3 = _____

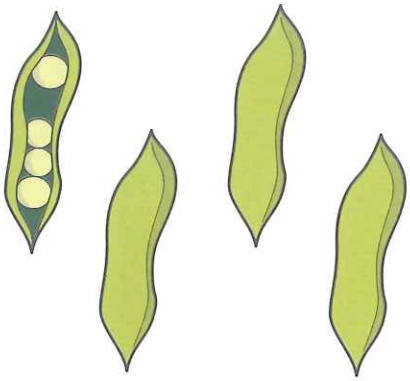

4 x 4 = _____

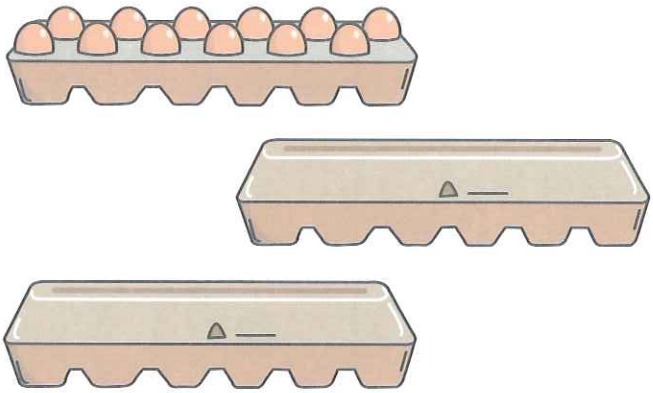

3 x 12 = _____

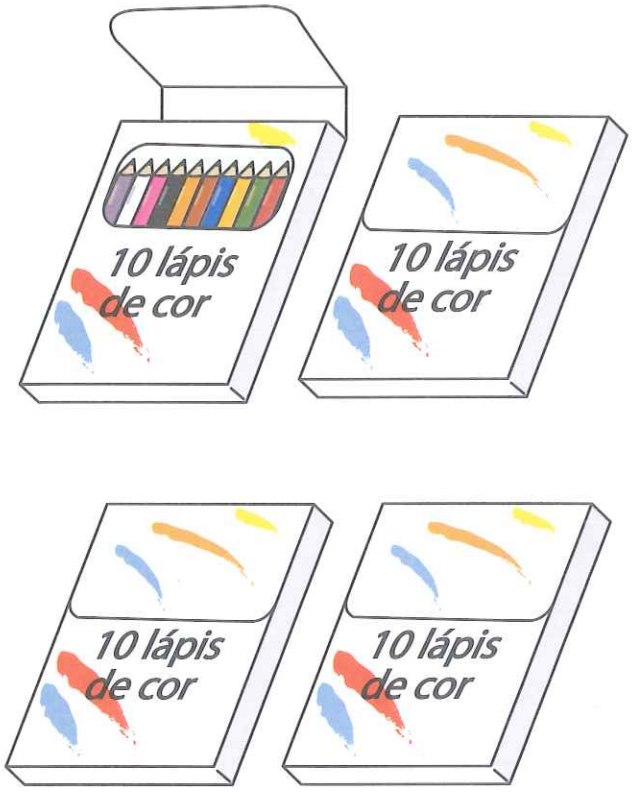

4 x 10 = _____

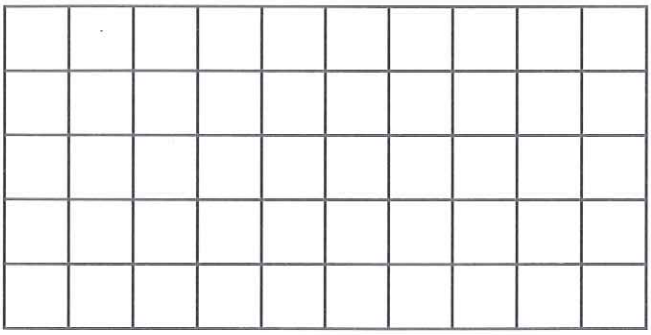

5 x 10 = _____

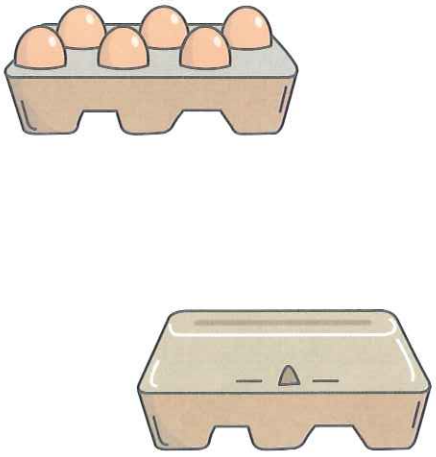

2 x 6 = _____

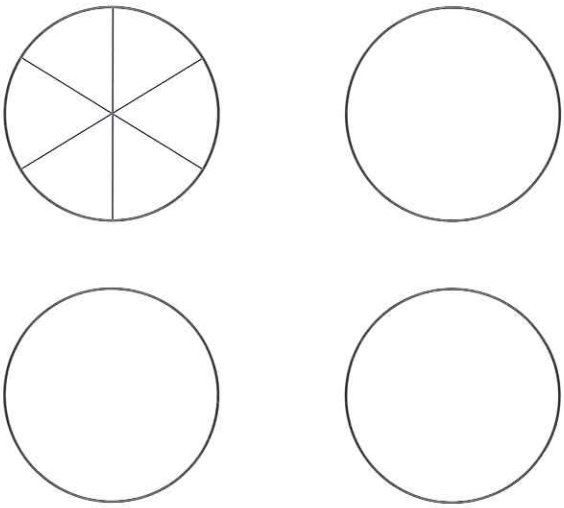

4 x 6 = _____